CHAN Chun Ho, CHAN Ka Ming, CHEUNG Lok Yin,
CHIU Yuet Ching, HO Mei Lin, JIANG Zhengxin, LI lok Yee@2017

Worksheet (B)

Name:_____ Class: _____ Date: _____

Read the table below. Work with your partner. Ask your partner the price of items using "How much is it?/How much are they?" and fill in the blanks.

Goods	Price
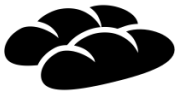	
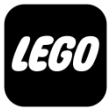	HK$ 100
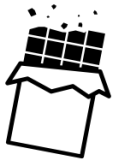	
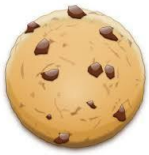	HK$ 24
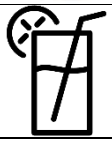	
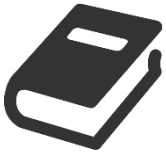	HK$ 78
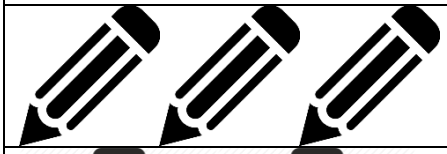	
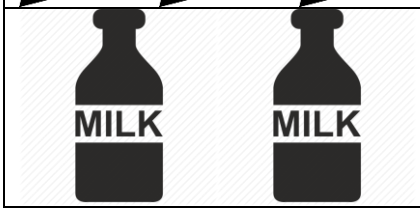	HK$ 22