A CLASS The Active Classroom
The Education University of Hong Kong

CHAN Chun Ho, CHAN Ka Ming, CHEUNG Lok Yin,
CHIU Yuet Ching, HO Mei Lin, JIANG Zhengxin, LI lok Yee@2017

Worksheet (A)

Name:_____ Class: _____ Date: _____

Read the table below. Work with your partner. Ask your partner the price of items using "How much is it?/How much are they?" and fill in the blanks.

Goods	Price
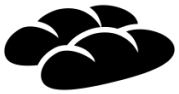	HK$ 13
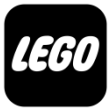	
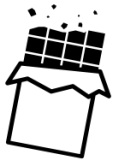	HK$ 22
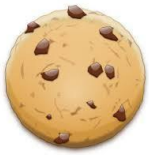	
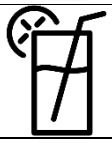	HK$ 7
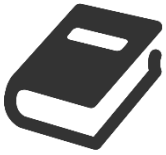	
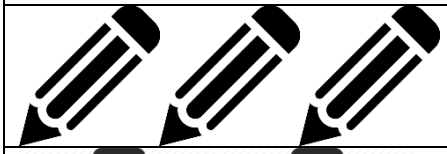	HK$ 10
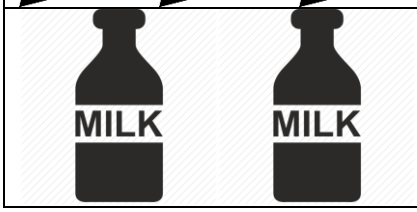	